Opgave 3a

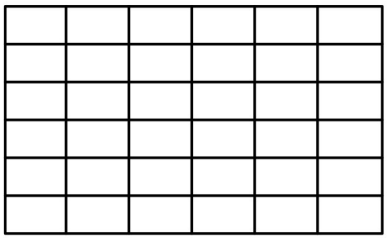

Opgave 3d

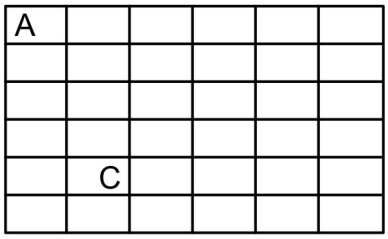

Opgave 4

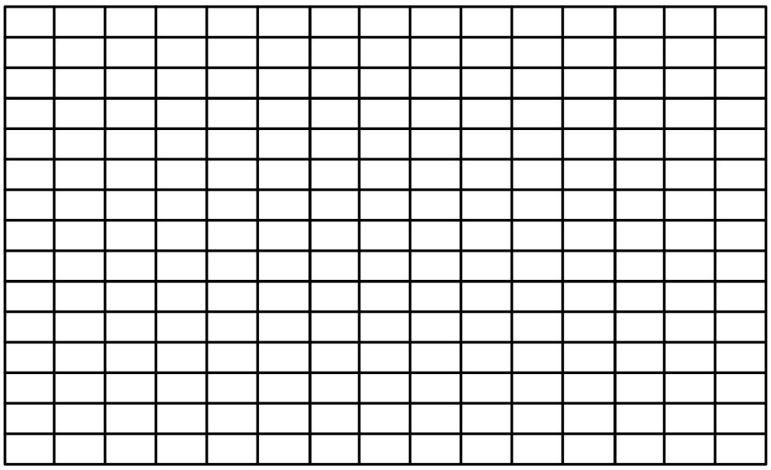

Opgave 9

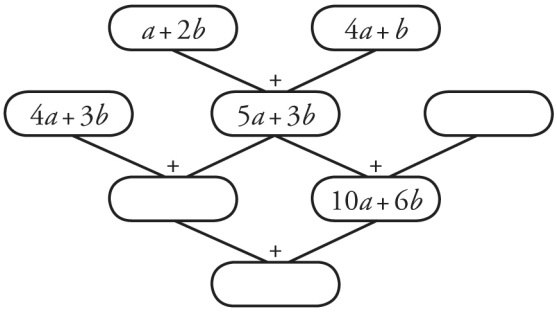

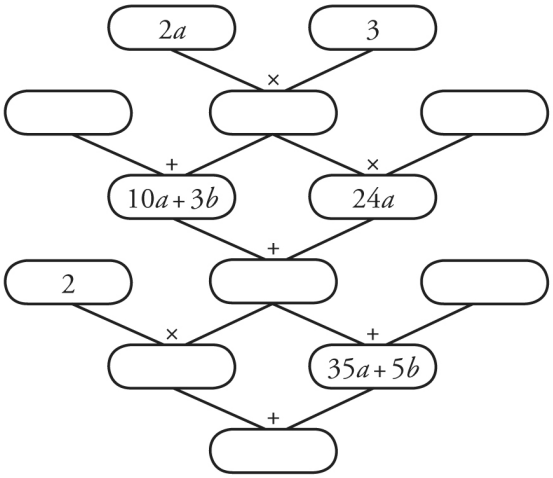

Opgave 10

$8a+9b$

$8a+6b$

$2(a+3b)+3(2a+b)$

$5a+3b+3a+3\cdot 2b$

$5b+4\cdot 2a+b$

$2a+4b+3(2a+b)$

$2(a+3b)+3\cdot 2a$

$8a+7b$

$3(2a+b)+2a+3b$

$2\cdot 3a+2b+2a+4b$

Opgave 12a

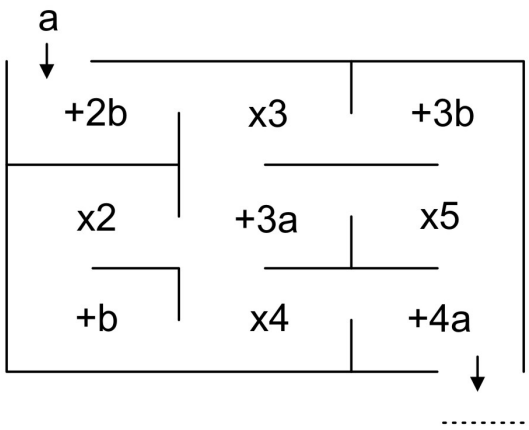

Opgave 13a

Opgave 17

Opgave 19

Opgave 20

Opgaven 22b

Opgave 23

Opgave 24

Opgave 25

Opgave 26a

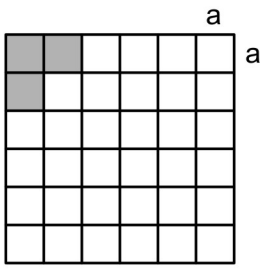

Opgave 27

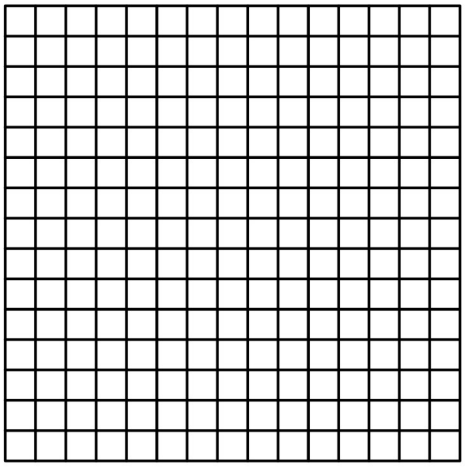

Opgave 33a

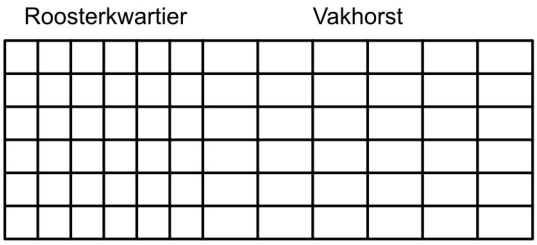

Opgave 34

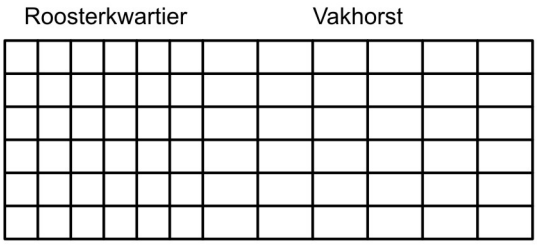

Opgave 35a

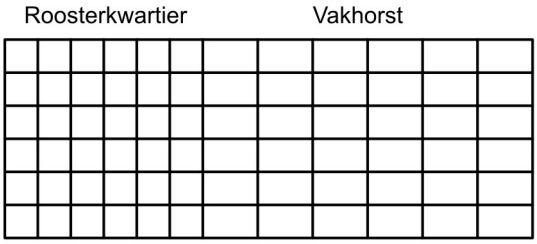

Opgave 37a

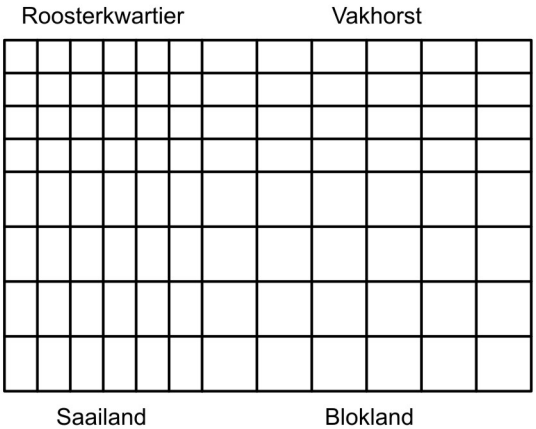

Opgave 37c

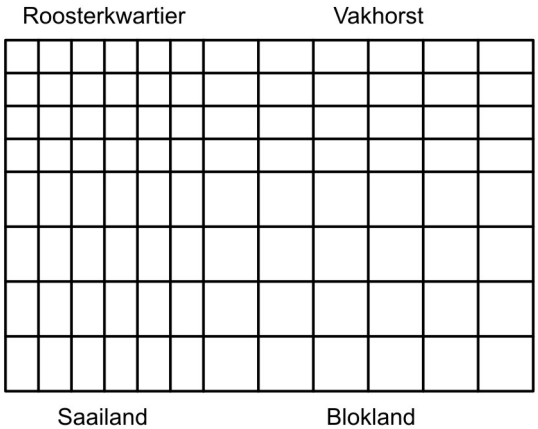

Opgave 38a

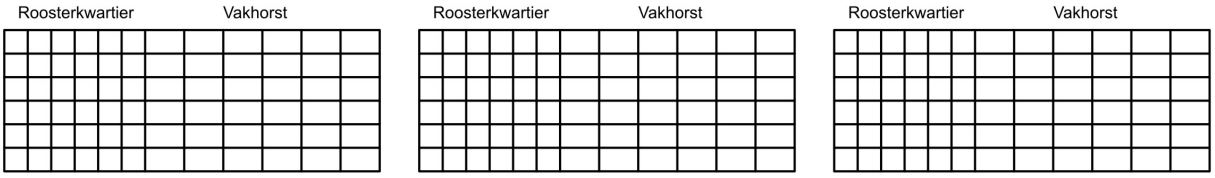

Opgave 38b

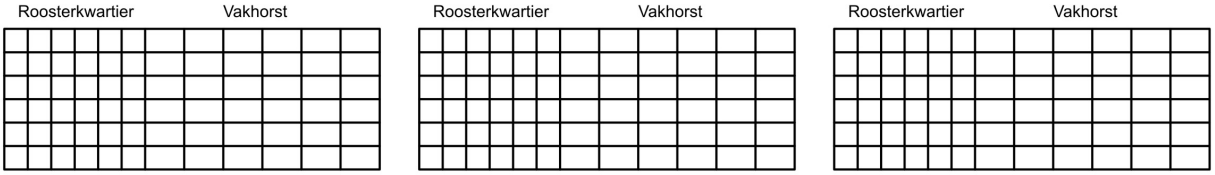

Opgave 40a

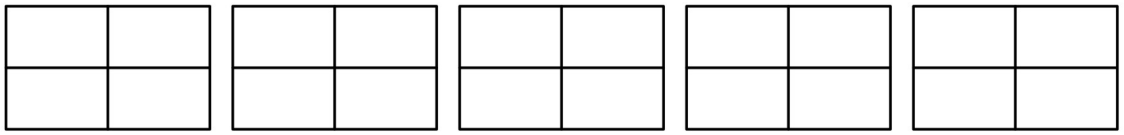

EXTRA OPGAVEN

Opgave 14a

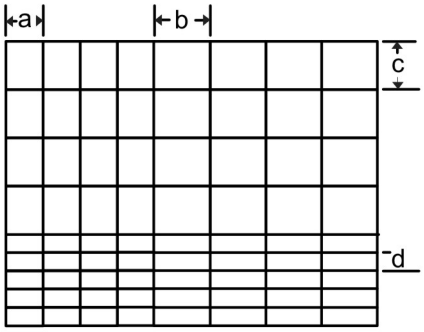

Opgave 14b

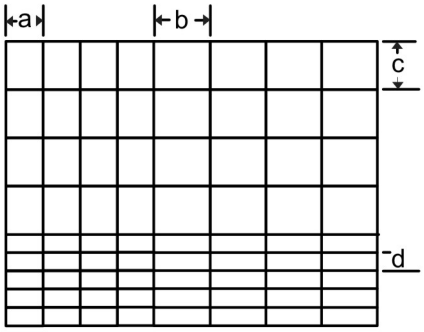

ACTIE

Opgave 1

$2a$	$3a+b$	$a+2b$	$3b$
$5a$	$6a+b$	$4a+2b$	$3a+3b$
$2a+2b$	$3a+3b$	$a+4b$	$5b$
$2a+4b$	$3a+5b$	$a+6b$	$7b$